NAME _____ DATE _____

ADDITION OR SUBTRACTION

Solve the following problems using the vertical method and number disks. There are five methods to do these problems some methods have been done. Try your level best to do remaining methods. (All methods covered for some problems to help you.

Example:

1) 417 + 293 = 710

Vertical method:

H	T	O
4 2 1	1 9 1	7 3
7	1	0

10 ones = 1 ten.

10 tens = 1 hundred.

Number disks:

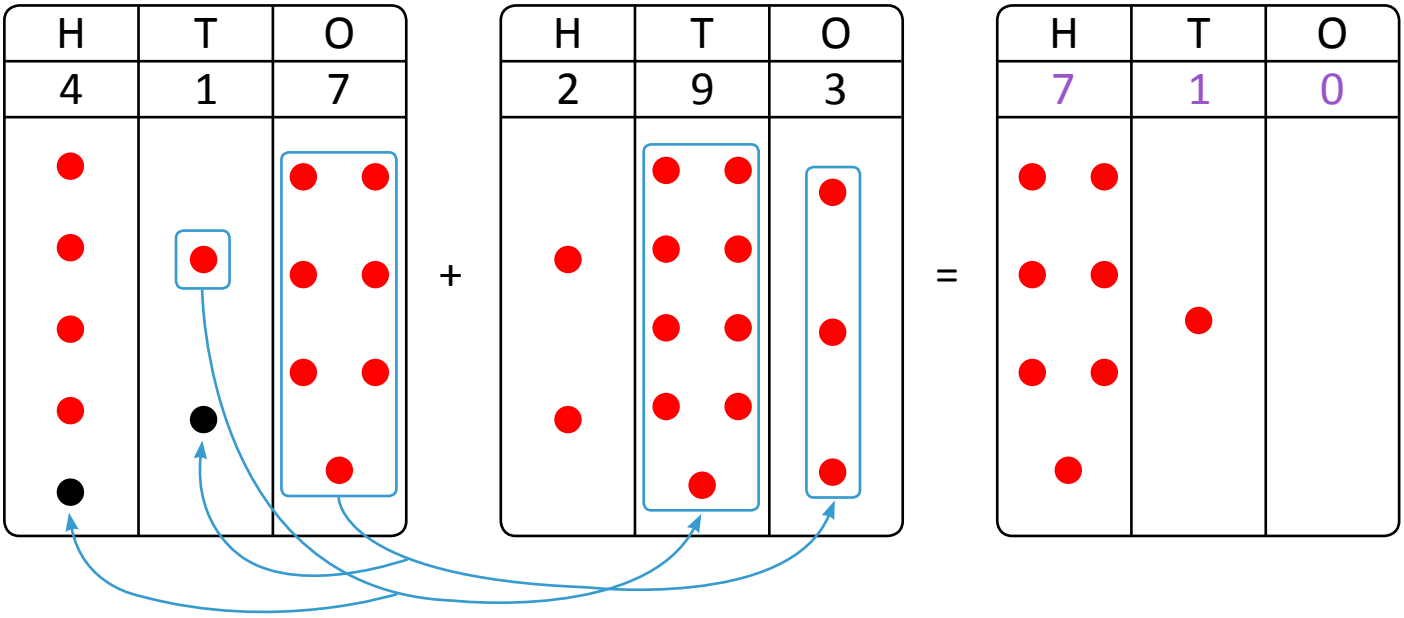

10 ones = 1 ten.

10 tens = 1 hundred.

417 + 293 = 710

edubuzzkids.com © 2015. All Rights Reserved.